Year 1 —Fractions Session 5

Finding a quarter of a shape

Task 1:

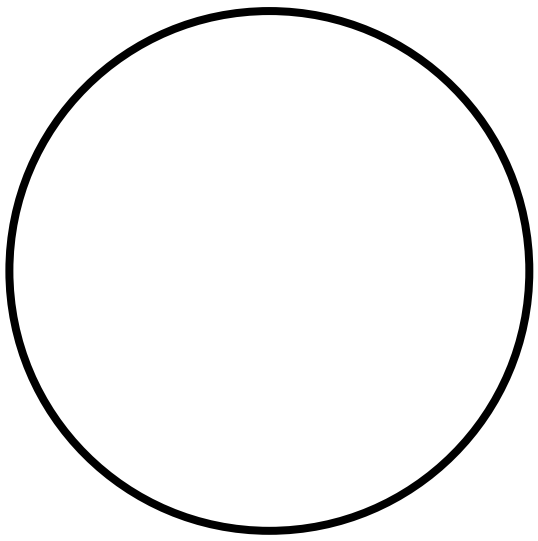

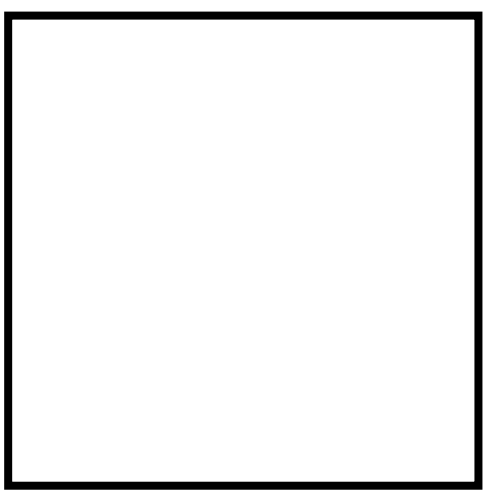

cut out these shapes. Can you fold them into quarters?
Can you fold them into quarters in more than one way?

Task 2: Can you explain your knowledge of quarters?

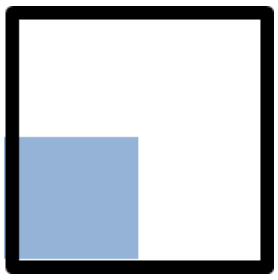

Is one quarter shaded?

Yes or No

I know because _____

_____

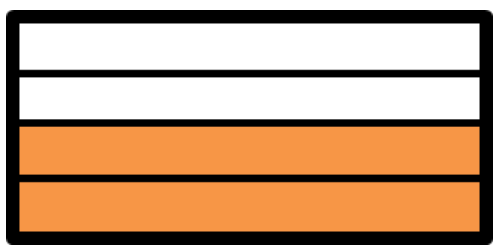

Is one quarter shaded?

Yes or No

I know because _____

_____