Year 1 —Multiplication

Making equal groups

Task 1—Draw the right amount of coloured spots in each circle.

Draw 3 equal groups of 5.

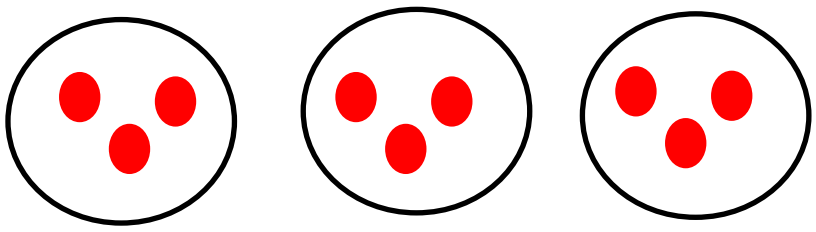

Draw 5 equal groups of 2.

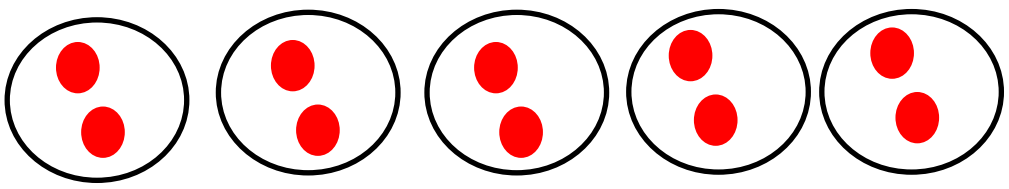

Draw 2 equal groups of 7. This time you have to draw your own groups.

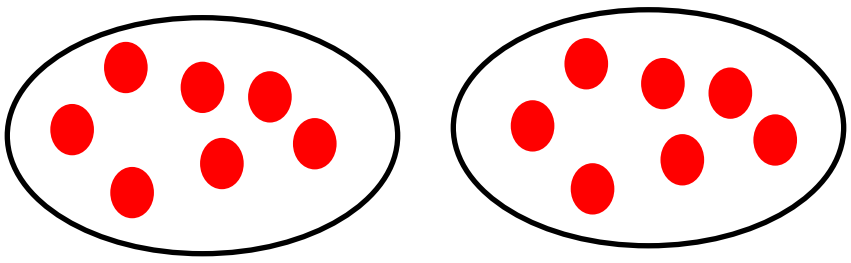

Task 2—

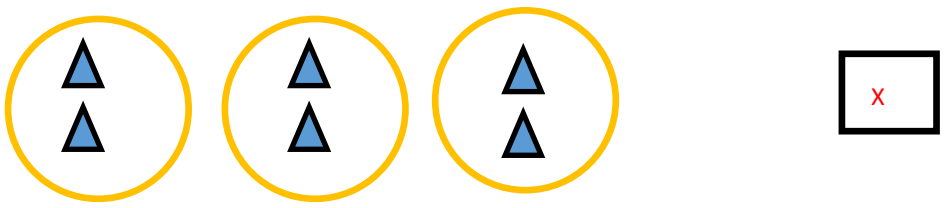

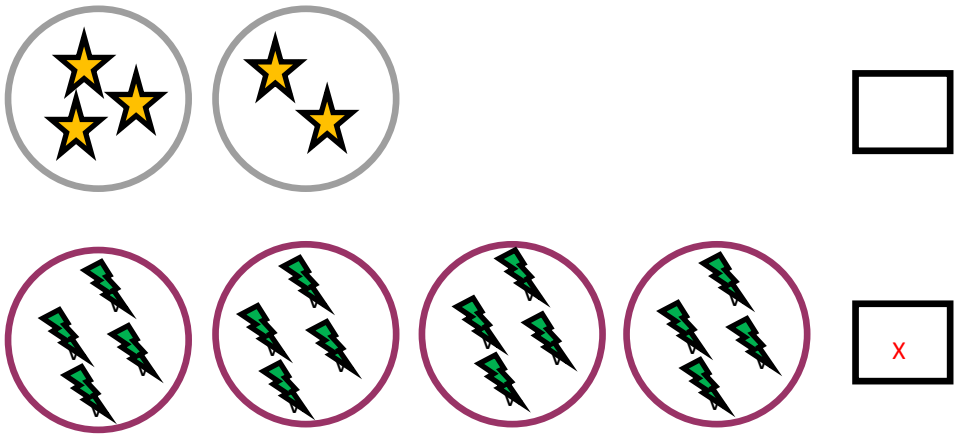

Put a tick next to the ones that are equal groups. .

Task 3—

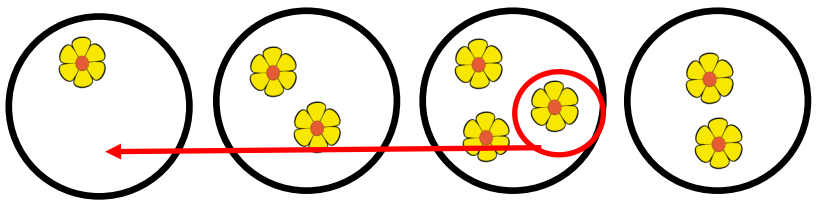

move one flower so that all the groups are equal.