Year 2—Measurement

Measuring using grams

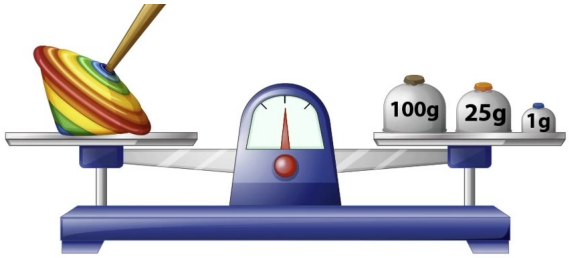

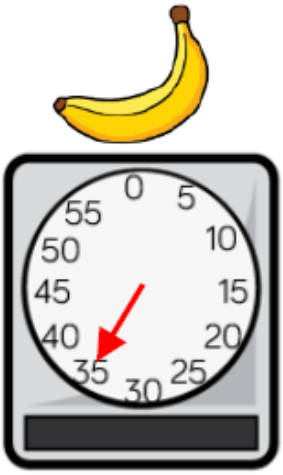

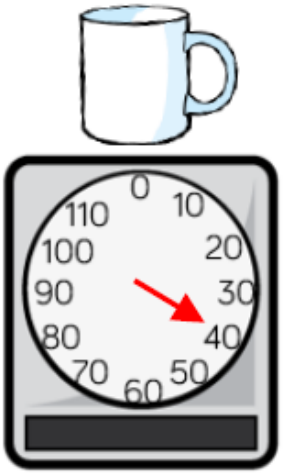

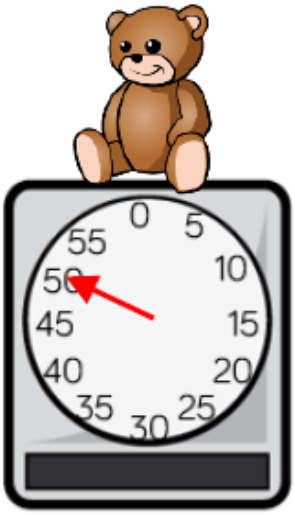

Read the scales to find out the mass of the object. Write the mass below. Don't forget your g afterwards so that we know what unit of measure you are using.

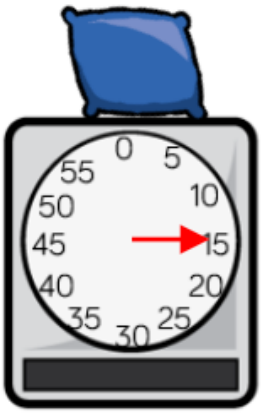

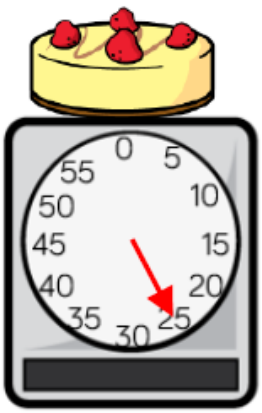

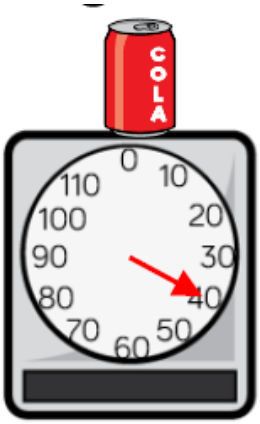

Read the scales to find the mass of each object.

Then, order them from h**eaviest to lightest.**

Heaviest

Lightest

Draw the needle onto the dials to show the weight of each bag.

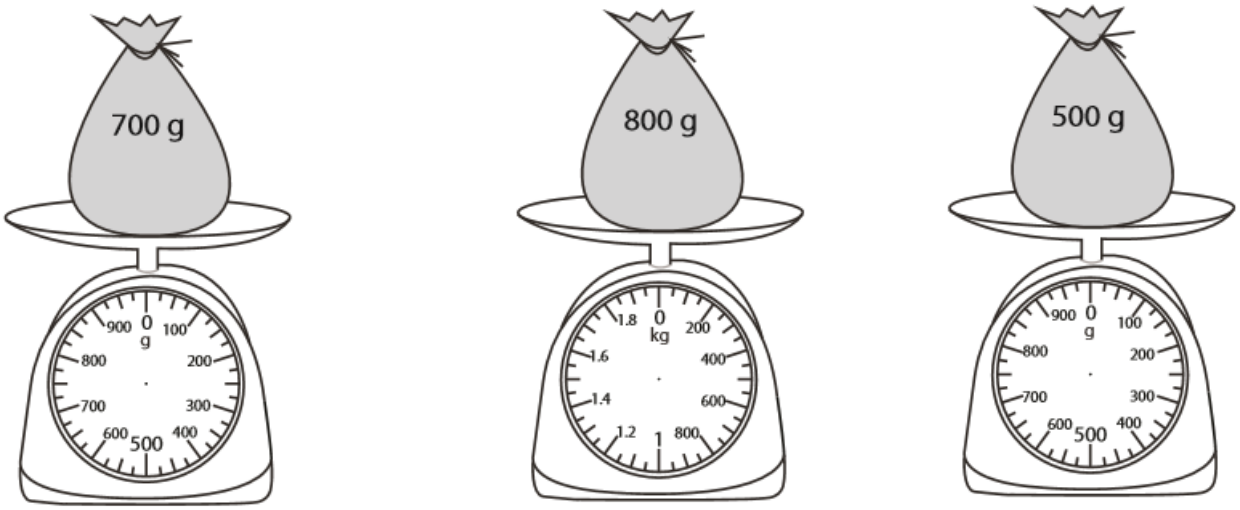

Use your knowledge of grams to solve this puzzle.

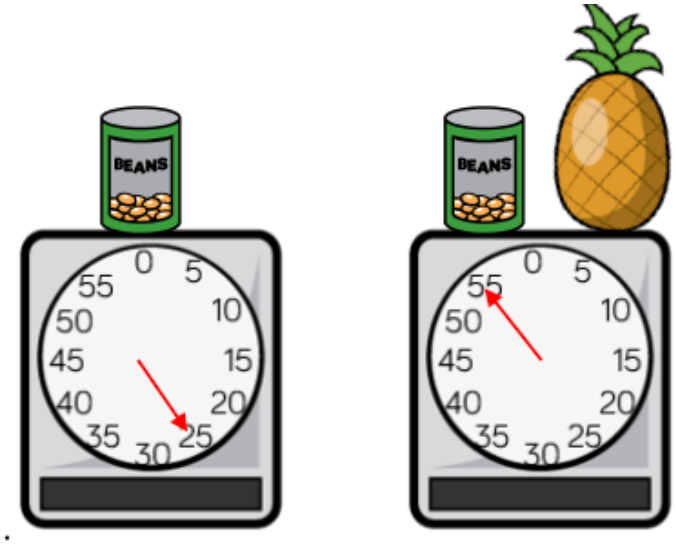

The 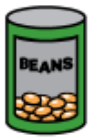

weighs ☐ g.

The 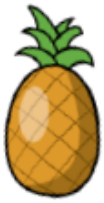 weighs ☐ g.