Year 2— Statistics Lesson1—Drawing simple tables.

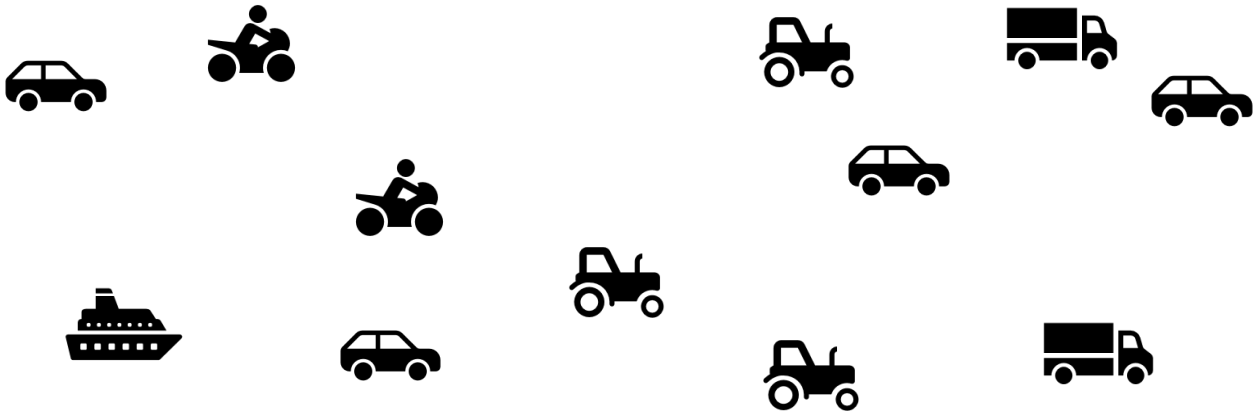

Use the information to complete the table below make sure you add your title

These are the different types of vehicles I have seen.

Vehicle	Total
Car	4
Motorbike	2
Tractor	3
Boat	2
Lorry	2

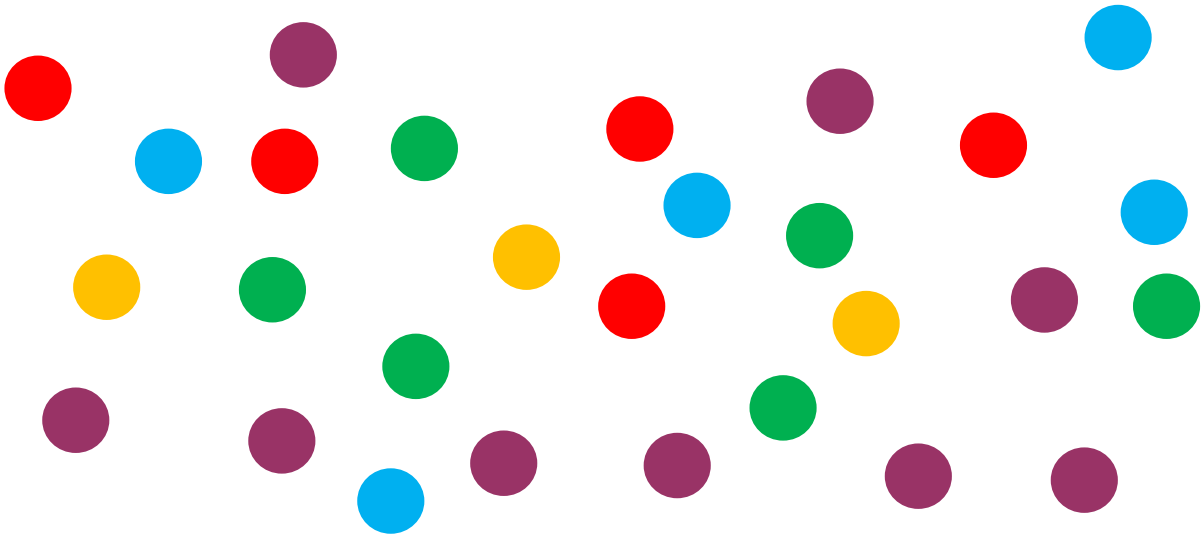

Use the information to complete the table below make sure you add your total

The different coloured sweets in my pack.

Colour	Total
Red	5
Blue	5
Orange	3
Green	6
Purple	9

Year 2— Statistics Lesson2 - Understanding a tally

Draw the correct tally to match the number

Number	Tally
2	
5	
8	
11	
16	
21	
26	

Look at the tally carefully. And write the correct number

Number	Tally
1	
6	
10	
12	
16	
19	
22	

Year 2— Statistics Lesson 3—drawing tally charts

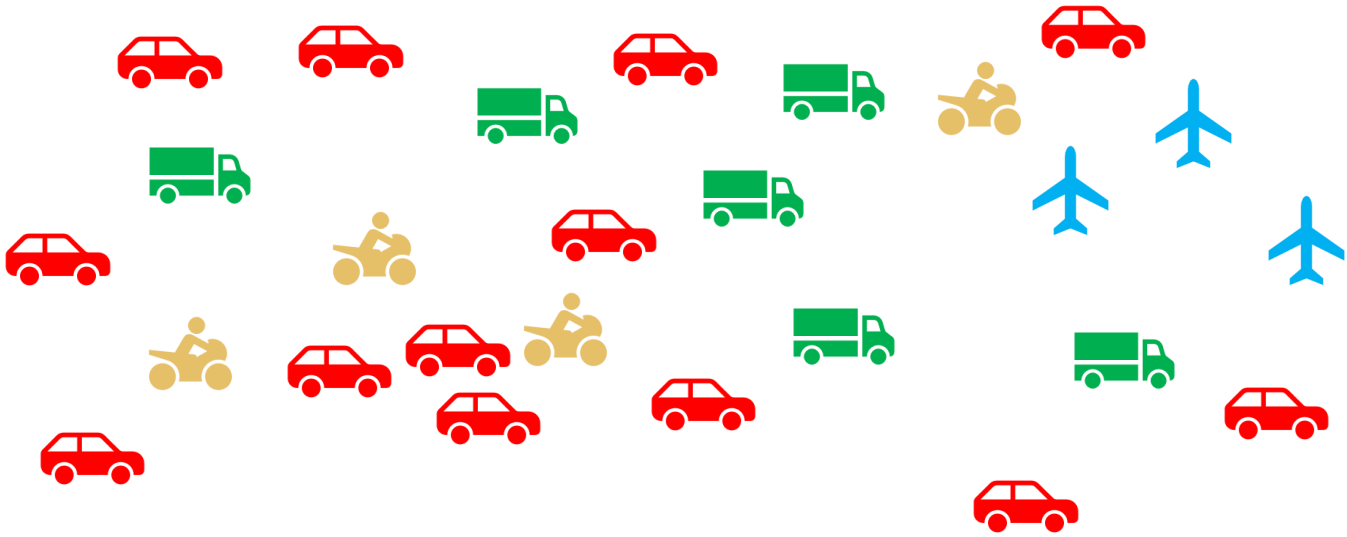

Draw a tally chart to show the number of different vehicles I saw.

These are the different types of vehicles I have seen.

Vehicle	Tally	Total
Car	𝍸 𝍸 |||	13
Lorry	𝍸 |	6
Bike	||||	4
Aeroplane	|	1

Use the information to complete the table below make sure you add your total

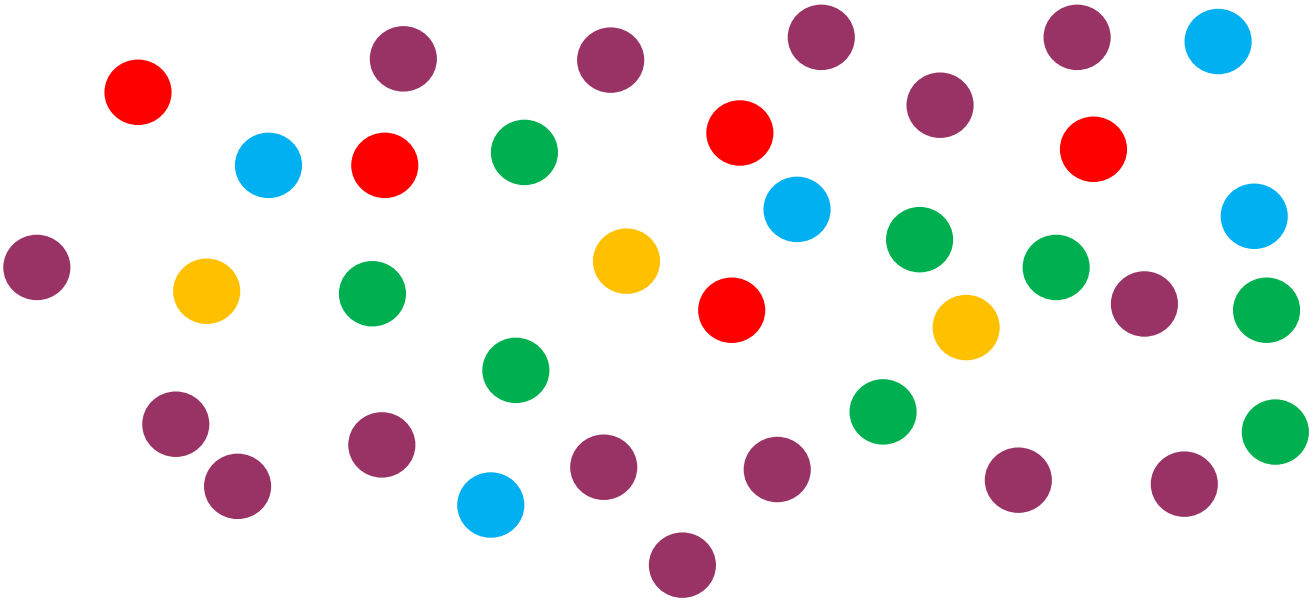

Draw a tally chart to show the different coloured sweets in the pack.

Colour	Tally	Total
Red		4
Blue		5
Green		8
Purple		15
Orange		3

Year 2— Statistics Lesson 4—pictograms

Fill in the total in each pictogram.

A pictogram to show the number of trains I saw each day

Key

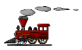 = 1 train

Day	Tally	Total
Thursday	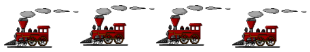	4
Friday	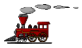	1
Saturday	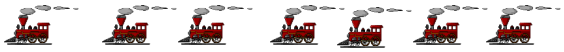	7
Sunday	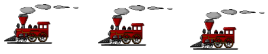	3

Fill in the total in each pictogram.

A pictogram to show the number of pancakes each child ate

Key

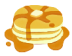 = 1 pancake

Day	Tally	Total
Mary	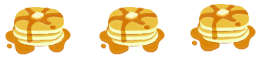	3
John	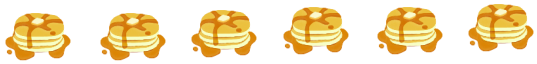	6
Amy	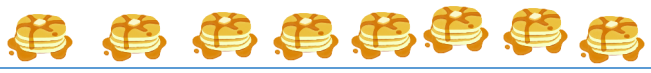	8
Pete	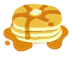	1

Draw the correct pictures to show the right total

A pictogram to show the number of red sweets in each coloured pack.

Key

= 1 red sweet

Day	Tally	Total
Thursday		2
Friday		4
Saturday		1
Sunday		3

A pictogram to show the number of each coloured balloon.

Key

= 1 balloon

Day	Tally	Total
Thursday		5
Friday		7
Saturday		9
Sunday		3