Year 2— Addition and subtraction

Number bonds to 100

Use the hundred squares to calculate these number bonds to 100.

41 + _____ = 100

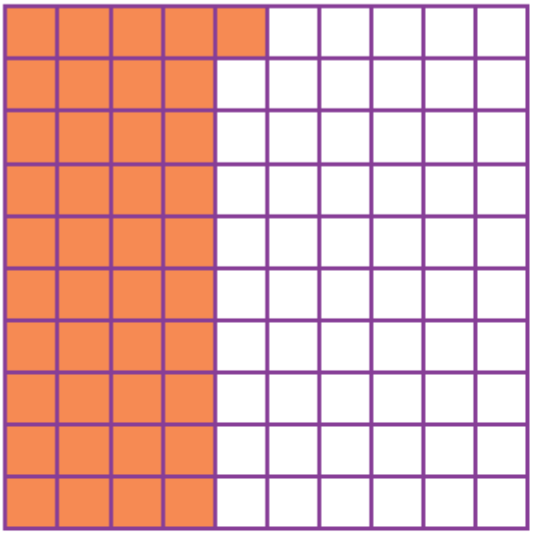

_____ + 25 = 100

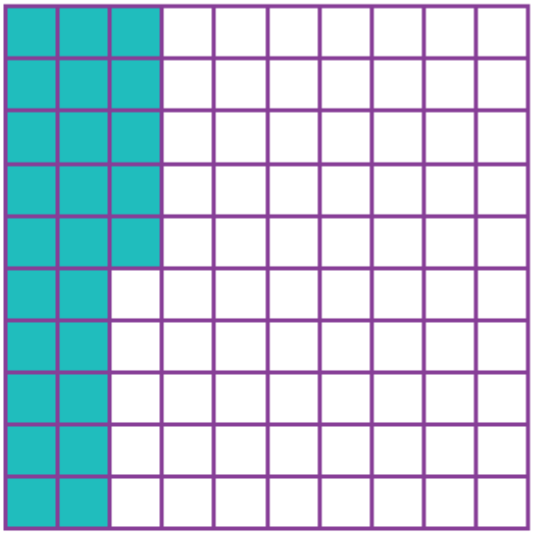

100 – 56 = _____

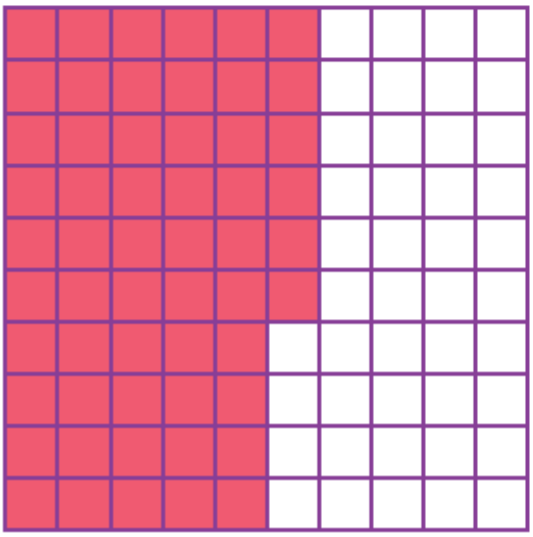

100 – _____ = 92

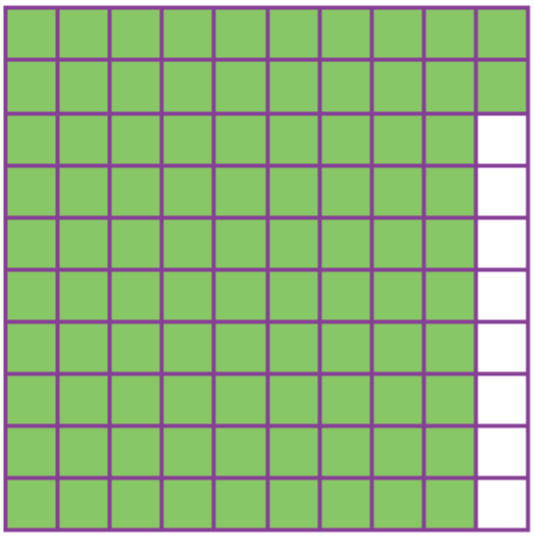

Rosie and Amir have each made a number using Base 10

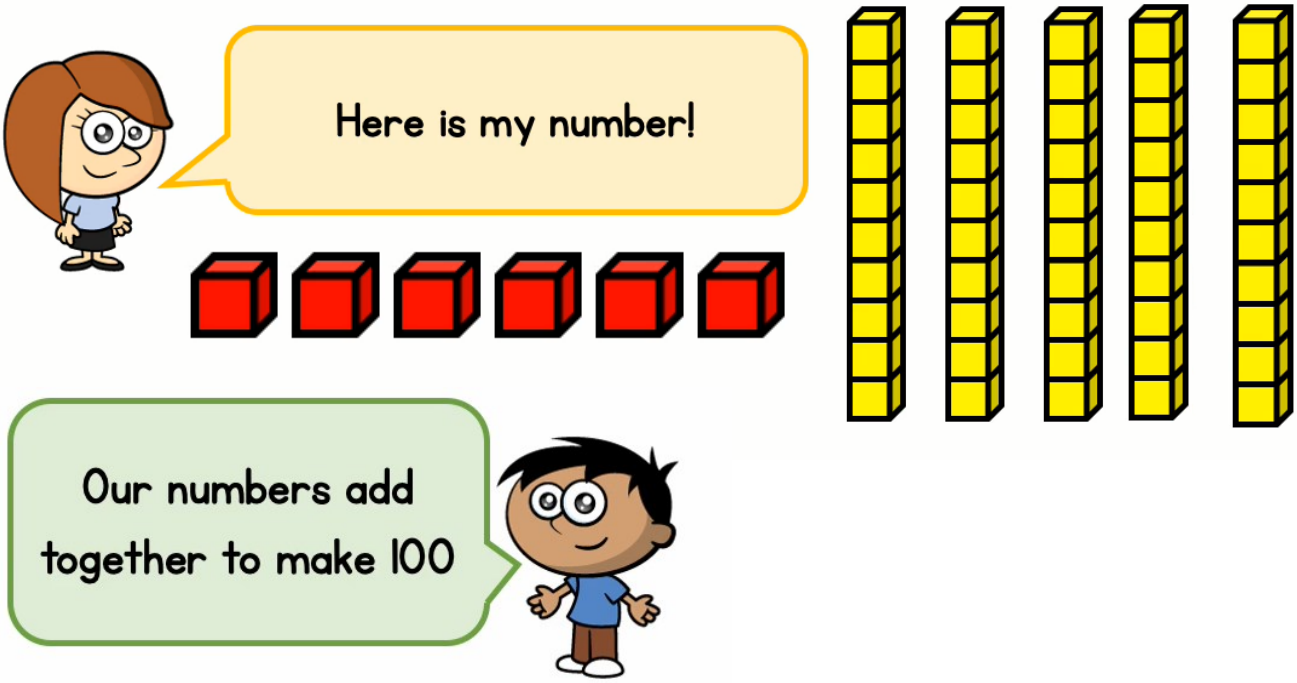

What number has Amir made?

Use your own chosen method to complete the bar model.

I have put spare 100 squares on the last page. In case you need them

100	
	26

100	
41	

100	
	52

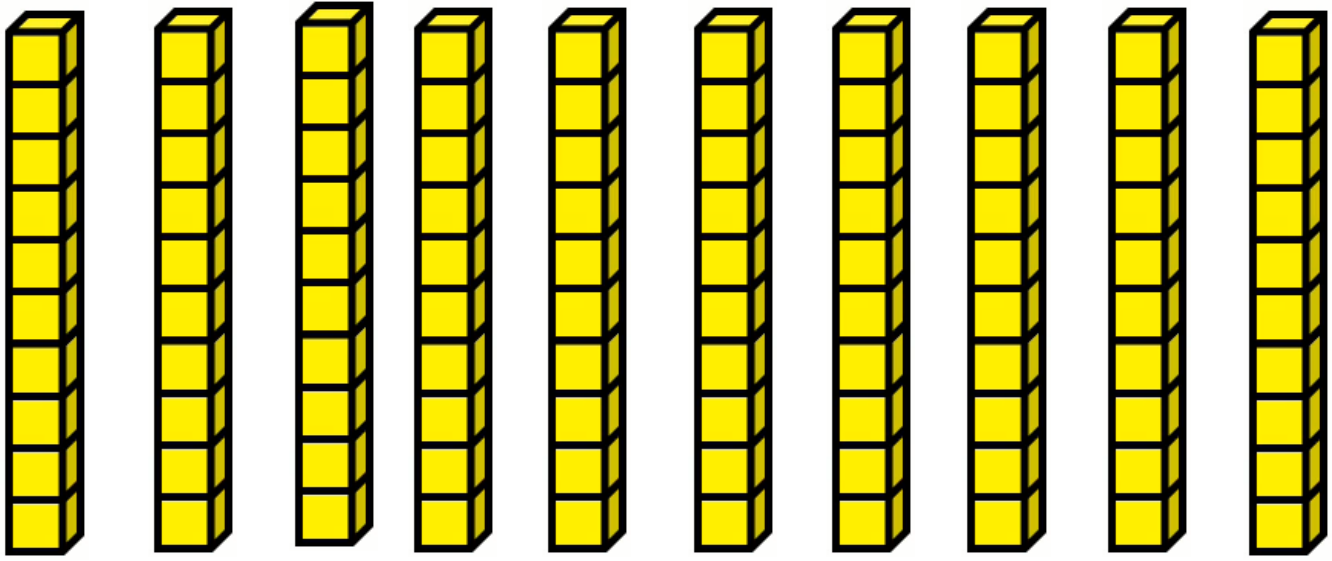

Tens and unit to cut out to help you.

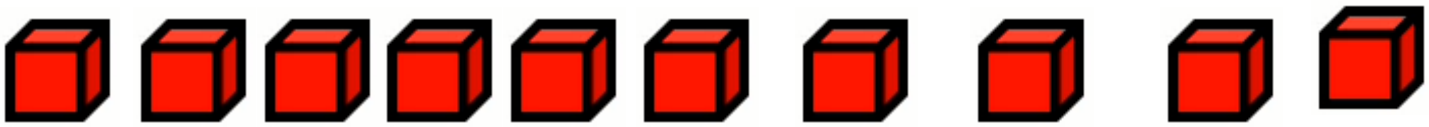

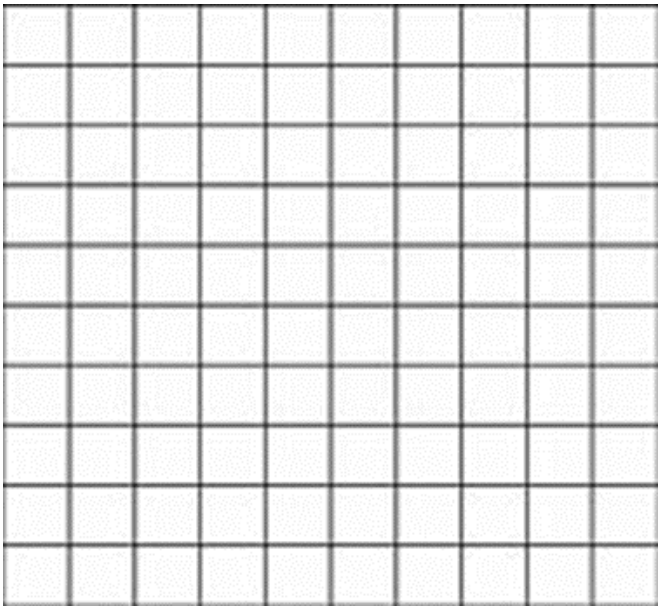

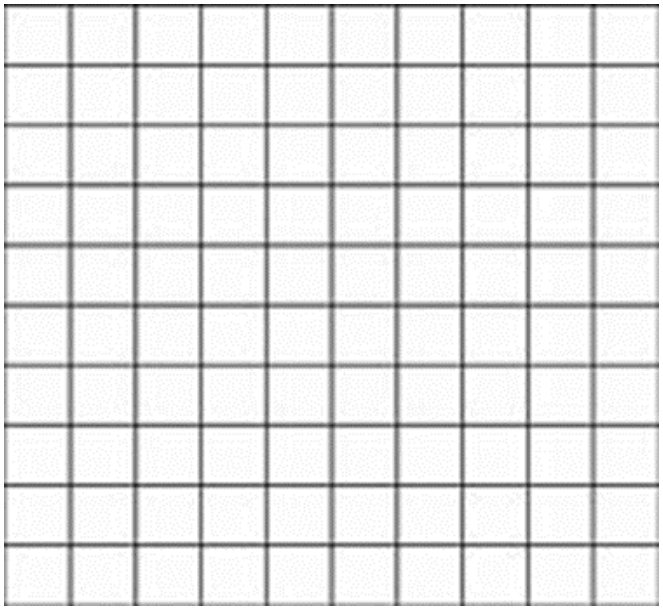

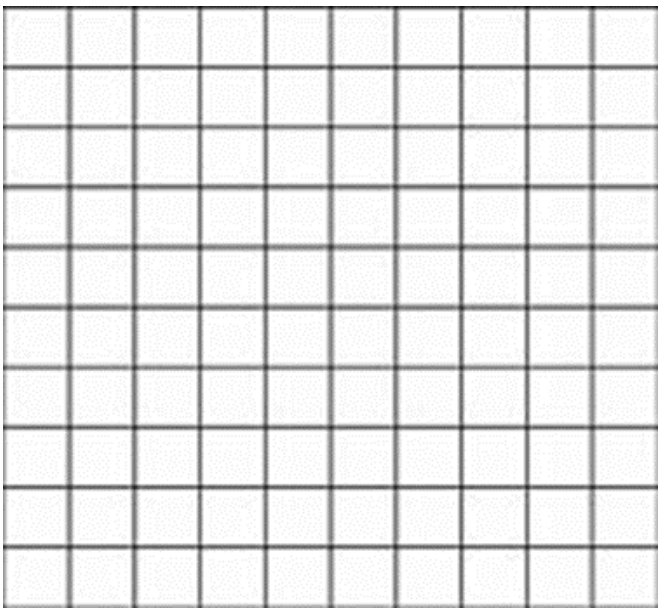

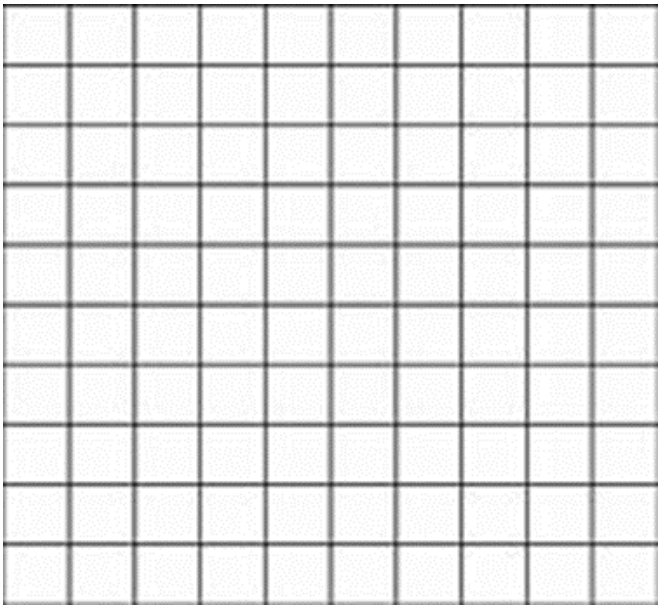

Extra 100 squares to help you.