Year 4 Decimals #3 writing hundredths

Fill in the fraction and decimal.

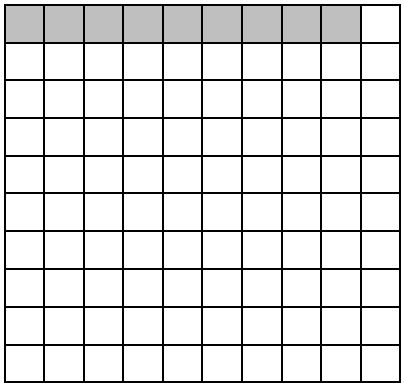

Fraction	Decimal

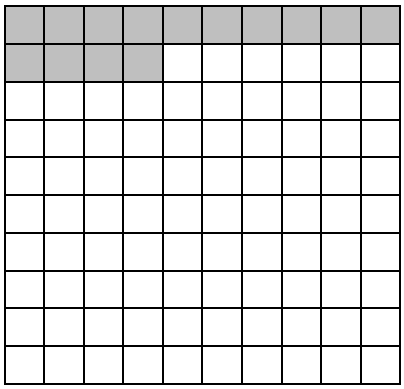

Fraction	Decimal

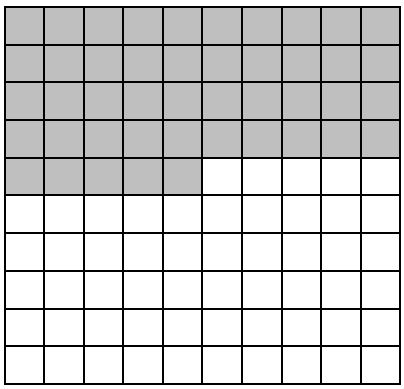

Fraction	Decimal

Complete the missing diagram/fraction/decimal

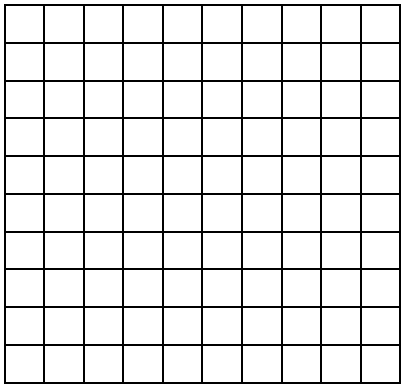

Fraction	Decimal
87/100	

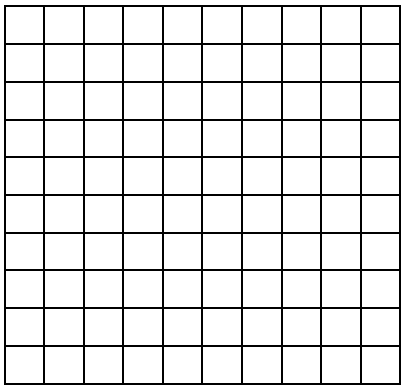

Fraction	Decimal
	0.74

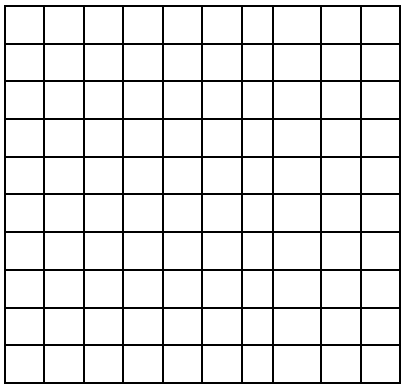

Fraction	Decimal
6/100	