Year 4—Naming points on a co-ordinate grid

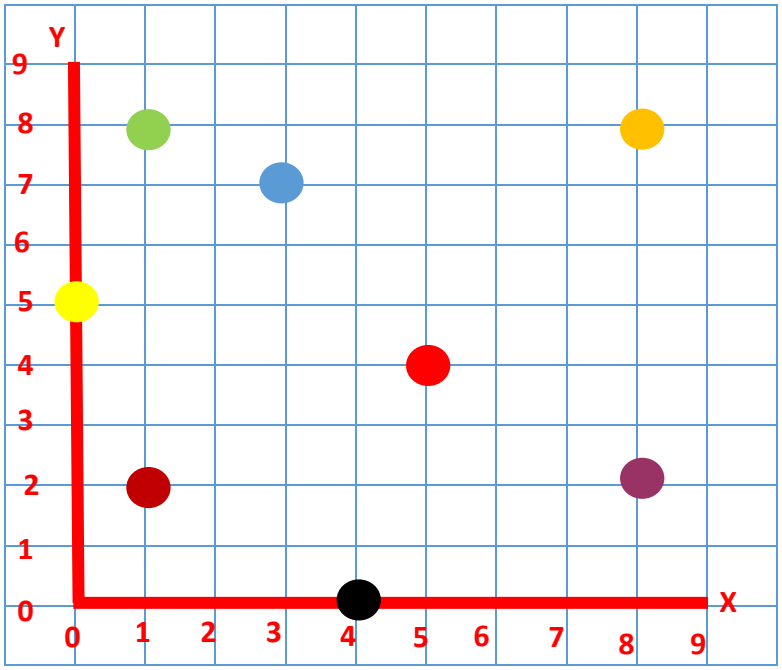

Task write the co-ordinates of the different coloured spots.

Blue (3 , 7)

Green (1 , 8)

Red (5 , 4)

Orange (8 , 8)

Purple (8 , 2)

Black (4 , 0)

Yellow (0 , 5)

Brown (1 , 2)

Year 4—Plotting points on a co-ordinate grid

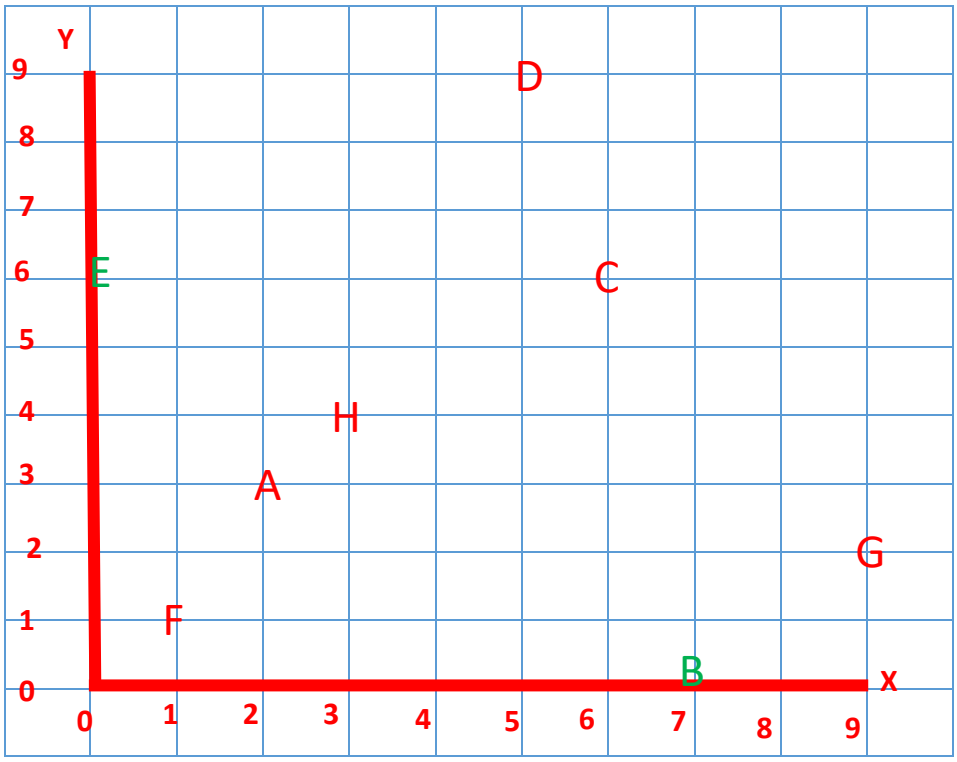

Plot each point onto the grid.

A (2,3)	E (0,6)
B (7,0)	F (1,1)
C (6,6)	G (9,2)
D (5,9)	H (3, 4)

Year 4—Lesson 44—describing translations

Write how the red shape has been translated to the blue shape.

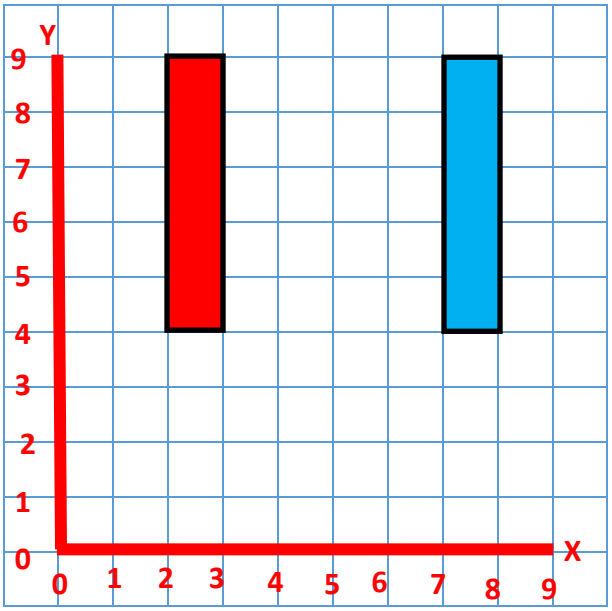

The red shape has been translated 5 squares right

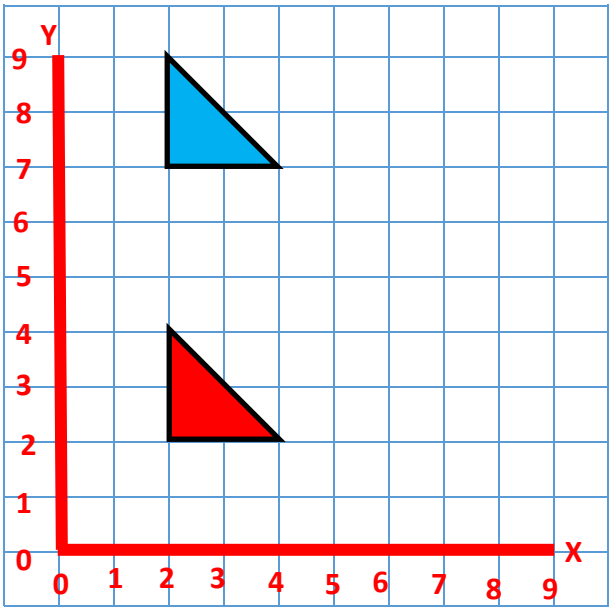

The red shape has been translated 5 squares up

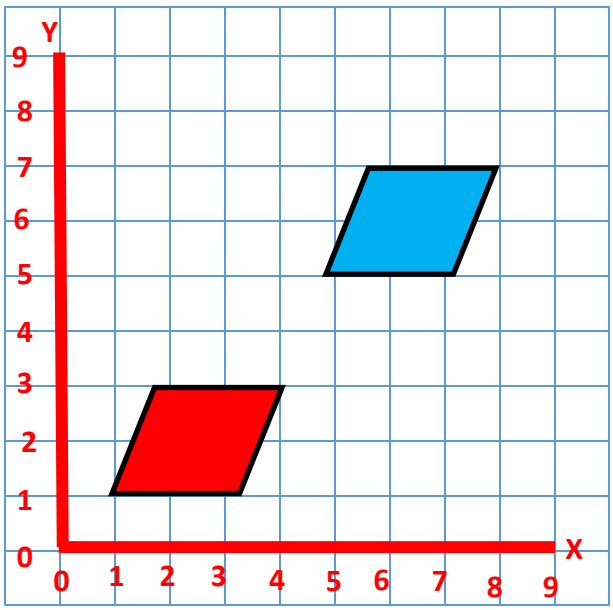

The red shape has been translated 4 squares right 4 squares up

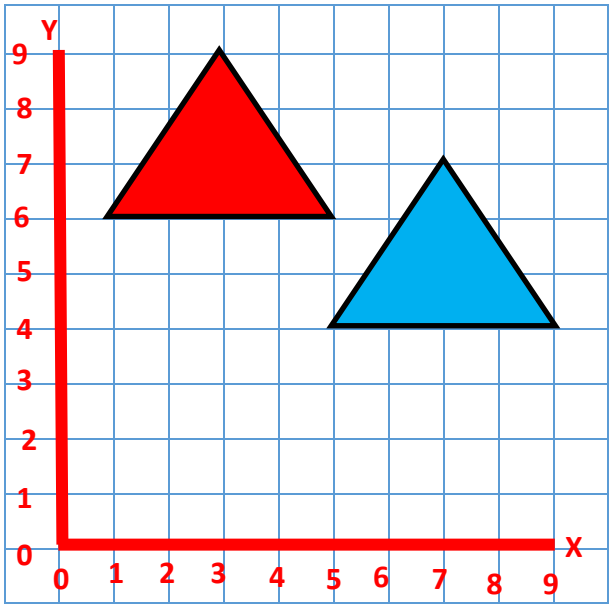

The red shape has been translated 4 squares right 2 squares down

Year 4—Lesson 44—describing translations

Find the missing co-ordinates.

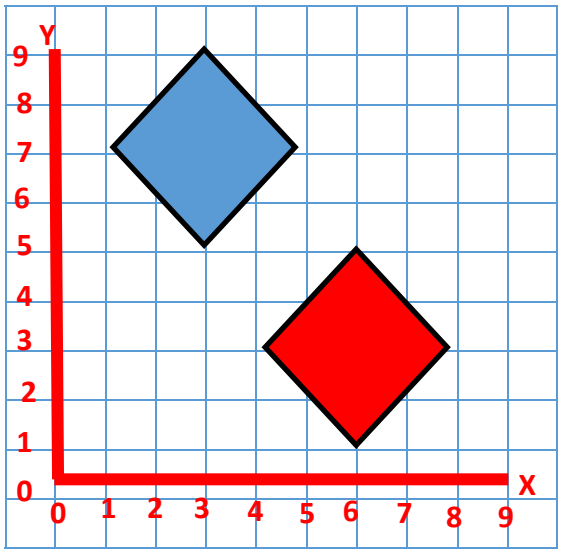

The red shape has been translated 4 squares up 4 squares left

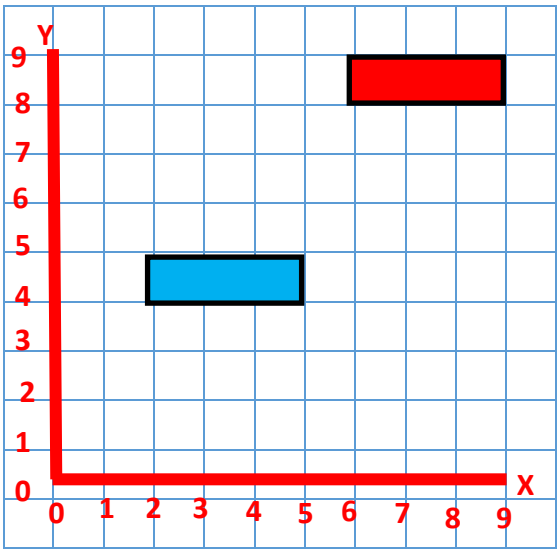

The red shape has been translated 4 squares left 4 squares down

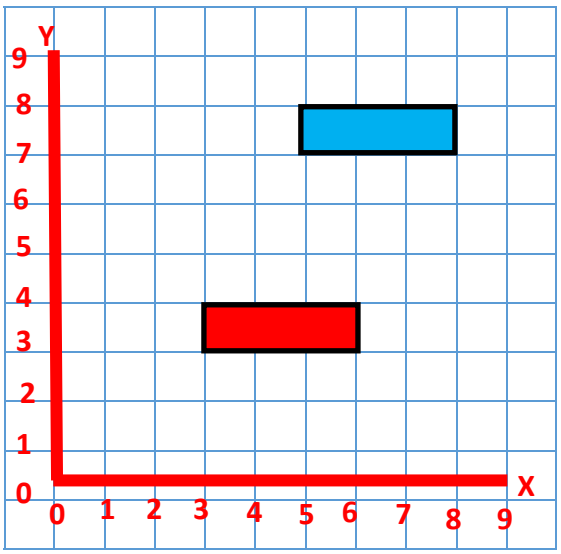

Explain the mistake.

I have translated the red shape to the blue shape. The translation is 4 squares right and 2 squares up.

Explain the mistake I have made.

They have translated the wrong way round they have translated 4 squares up instead of right and 2 squares right instead of up.