Year —Revision 18—Simplifying fractions

Circle all the fractions that can't be simplified.

$\frac{6}{15}$ $\frac{3}{7}$ $\frac{9}{12}$ $\frac{4}{9}$

$\frac{1}{2}$ $\frac{8}{6}$ $\frac{9}{21}$ $\frac{5}{13}$

Write each fraction in its most simplified form.

$\frac{8}{64}$ $\frac{\square}{\square}$ $\frac{9}{36}$ $\frac{\square}{\square}$

$\frac{7}{21}$ $\frac{\square}{\square}$ $\frac{10}{15}$ $\frac{\square}{\square}$

$\frac{18}{24}$ $\frac{\square}{\square}$ $\frac{24}{48}$ $\frac{\square}{\square}$

Match each fraction to its simplified form. Which one is the odd one out?

$\frac{1}{7}$ $\frac{6}{13}$ $\frac{4}{8}$ $\frac{3}{5}$

$\frac{2}{3}$

$\frac{10}{15}$ $\frac{6}{42}$

$\frac{1}{2}$

$\frac{15}{25}$

$\frac{14}{18}$ $\frac{7}{9}$

$\frac{18}{39}$

$\frac{1}{9}$