Year —Revision 24—adding mixed numbers.

Fill in the missing boxes to convert between mixed numbers and improper fractions

$$1\frac{2}{5} + \frac{3}{15} = \square$$

$$2\frac{1}{4} + \frac{5}{8} = \square$$

$$1\frac{11}{12} + \frac{3}{4} = \square$$

$$2\frac{2}{3} + \frac{1}{8} = \square$$

$$3\frac{1}{5} + \frac{7}{8} = \square$$

Solve the problems

Maria had 2 1/4 bags of popcorn. Kathryn bought an extra 3/8 of a bag. How much did they have altogether?

James had 1 5/8 of a container of squash. Rob poured in another 5/6. How much was there altogether?